NAME _____ DATE _____

WORD PROBLEMS

Make a ten to add with in 20.

1) Matthew made 9 paper boats and 7 paper rockets. Nicholas made 7 boats and 6 rockets with paper. How many paper toys Matthew made?

a) How many paper toys Matthew made?

9 + 7

6 ◯

7 + __ = 10

10 + 6 = ___.

∴ 9 + 7 = ___.

Matthew made ___ paper toys.

b) How many paper toys Nicholas made?

7 + 6

3 ◯

6 + __ = 10

10 + 3 = ___.

∴ 7 + 6 = ___.

Nicholas made ___ paper toys.

---

2) Ashlyn has 8 barbie dolls and 6 princess dolls. Alexia has 9 barbie dolls and 9 princess dolls.

a) How many dolls Ashlyn have?

8 + 6

2 ◯

8 + 2 = 10

10 + __ = ___.

∴ 8 + 6 = ___.

Ashlyn has ___ dolls.

b) How many dolls Alexia have?

9 + 9

◯ 8

9 + __ = 10

10 + 8 = ___.

∴ 9 + 9 = ___.

Alexia has ___ dolls.

edubuzzkids.com © 2013. All Rights Reserved.